

Name: _____


Date: _____

Score: _____ /6

Year 1 – Arithmetic Questions

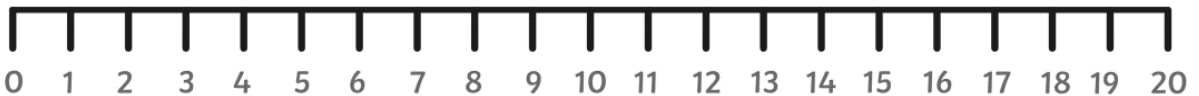
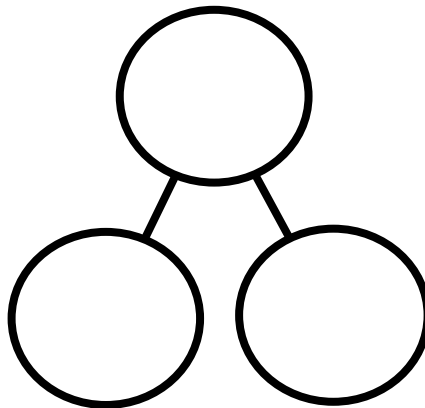
Adding/Subtracting Involving 10s:

1) $10 - 8 =$



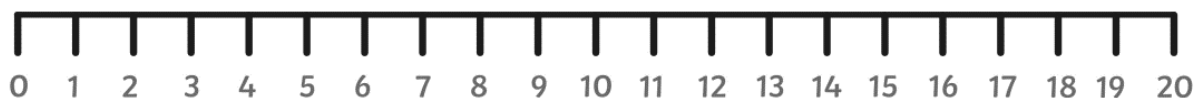

Addition:

2) $9 + 4 =$



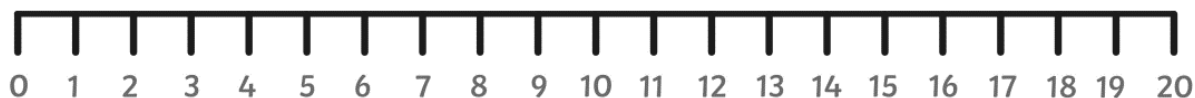
Subtraction

$$3) 13 - 5 =$$




Missing Number Problems:

$$4) 4 + \boxed{} = 9$$



Division:

5) 10 shared into 2 equal groups



Multiplication:

6) 3 lots of 4

